Math
06/01/2020

**Student Name:** _____

**Class:** _____

**Date:** _____

**Instructions:** **Read each question carefully and select the correct answer.**

**1.** Sophie had 36 cookies. She ate 4 of them as a snack. How would you figure out how many cookies Sophie has now?

**A.** 40 - 4 = 36 cookies
**B.** 40 + 4 = 44 cookies
**C.** 36 - 4 = 32 cookies
**D.** 36 + 4 = 40 cookies

**2.** Myra and her dog lost 3 balls at the park last month. They also lost 4 balls at the park this month. How would you figure out how many balls Myra and her dog lost at the park altogether?

**A.** 4 - 3 = 1 ball
**B.** 7 - 4 = 3 balls
**C.** 3 + 4 = 7 balls
**D.** 4 + 1 = 5 balls

**3.** Rita's school activities are listed below.

| | |
|---|---|
| Reading | 1st |
| Art | 2nd |
| Recess | 3rd |
| Writing | 4th |
| Math | 5th |
| Lunch | 6th |
| Science | 7th |
| Recess | 8th |
| Music | 9th |

What is Rita's ninth activity?

**A.** Music
**B.** Reading
**C.** Recess
**D.** Science

**4.**

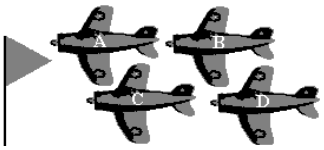

Which plane will most likely be the 2nd to fly past the flag?

**A.** 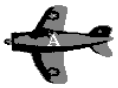


**B.** 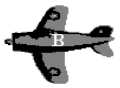


**C.** 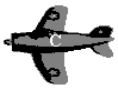


**D.** 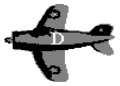


**5.**

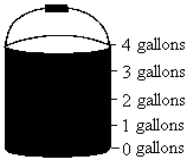

What is the greatest amount this paint can is able to hold?

**A.** 4 gallons
**B.** 3 gallons
**C.** 2 gallons
**D.** 1 gallon

**6.**

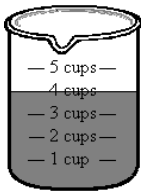

How many cups of soup are in the measuring cup?

**A.** 4 cups
**B.** 3 cups
**C.** 2 cups
**D.** 1 cup

**7.** Open House is from 6:00P.M. until 7:30P.M. How long is Open House?

**A.** 2 hours
**B.** 2 hours 30 minutes
**C.** 1 hour
**D.** 1 hour 30 minutes

**8.** Ariel got to the birthday party at 2:00P.M. She left the party at 4:30P.M. How long was Ariel at the party?

**A.** 1 hour 30 minutes
**B.** 2 hours 30 minutes
**C.** 2 hours
**D.** 1 hour

**9.**

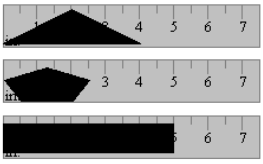

Put the objects in order from <u>shortest</u> to <u>longest</u>.

**A.** 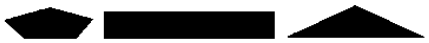

**B.** 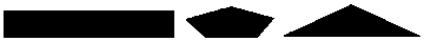

**C.** 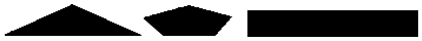

**D.** 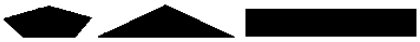

**10.**

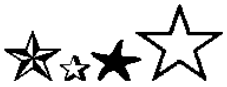

Put the objects in order from <u>shortest</u> to <u>tallest</u>.

**A.** 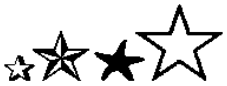

**B.** 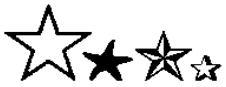

**C.** 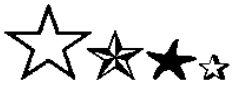

**D.** 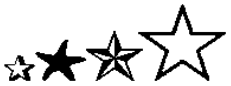

**11.** **Add.**

$$\begin{array}{r} 5 \\ +\ 3 \\ \hline \end{array}$$

**A.** 2
**B.** 6
**C.** 8
**D.** 7

**12.** **Add.**

$$\begin{array}{r} 3 \\ +\ 6 \\ \hline \end{array}$$

**A.** 9
**B.** 6
**C.** 8
**D.** 3

**13.**

$$\begin{array}{r} 56 \\ +\ 28 \\ \hline \end{array}$$

**A.** 84
**B.** 55
**C.** 78
**D.** 69

**14.**

$$\begin{array}{r} 19 \\ +\ 36 \\ \hline \end{array}$$

**A.** 55
**B.** 48
**C.** 59
**D.** 45

**15.** Kami picked 77 oranges on Saturday. On Sunday, she picked 55 more oranges.

How many oranges did she pick?

**A.** 132 oranges
**B.** 22 oranges
**C.** 122 oranges
**D.** 144 oranges

**16.** The monkey ate 7 bananas for lunch.
He ate 10 bananas for dinner.

How many bananas did the monkey eat?

**A.** 15 bananas
**B.** 10 bananas
**C.** 17 bananas
**D.** 19 bananas

**17.** **Subtract.**

$$\begin{array}{r} 5 \\ -\ 4 \\ \hline \end{array}$$

**A.** 1
**B.** 3
**C.** 2
**D.** 9

**18.** **Subtract.**

$$\begin{array}{r} 5 \\ -\ 2 \\ \hline \end{array}$$

**A.** 4
**B.** 7
**C.** 3
**D.** 2

**19.**

$$\begin{array}{r} 73 \\ -\ 29 \\ \hline \end{array}$$

**A.** 44
**B.** 48
**C.** 92
**D.** 102

**20.**

$$\begin{array}{r} 92 \\ -38 \\ \hline \end{array}$$

**A.** 54
**B.** 130
**C.** 62
**D.** 120

**21.** Mark has 21 toy trucks.
Huy has 7 toy trucks.

How many more trucks does Mark have than Huy?

**A.** 7 trucks
**B.** 14 trucks
**C.** 15 trucks
**D.** 28 trucks

**22.** 59 oranges were in a basket.
25 were sold.

How many oranges were left in the basket?

**A.** 84 oranges
**B.** 26 oranges
**C.** 34 oranges
**D.** 79 oranges

**23.** Which one is correct?

**A.** $113 > 99$
**B.** $86 < 78$
**C.** $24 > 127$
**D.** $65 < 52$

**24.** Which one is correct?

**A.** $18 < 11$
**B.** $65 < 56$
**C.** $39 < 27$
**D.** $46 < 51$

**25.** What is the total amount of 4 quarters?

**A.** $1.00
**B.** $4.00
**C.** 50¢
**D.** 75¢

**26.** What is the total of 25¢ and one quarter?

**A.** 26¢
**B.** 50¢
**C.** 30¢
**D.** 45¢

**27.**

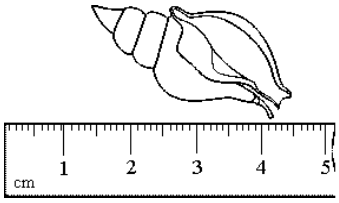

Look at the picture and then answer the question.

About how long is this shell?

**A.** 4.5 cm
**B.** 4 cm
**C.** 3 cm
**D.** 5 cm

**28.**

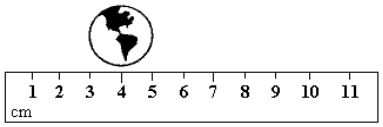

About how wide is this world sticker?

**A.** 3 cm
**B.** 5 cm
**C.** 2 cm
**D.** 4 cm

**29.**

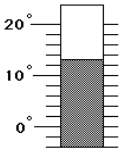

What temperature does the thermometer show?

**A.** 13º
**B.** 11.5º
**C.** 11º
**D.** 15º

**30.**

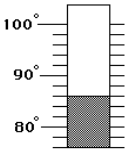

What temperature does this thermometer show?

**A.** 86º
**B.** 83º
**C.** 98º
**D.** 85º

**31.**

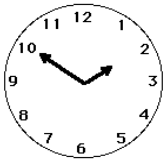

What time does this clock read?

**A.** 12:10
**B.** 2:50
**C.** 1:50
**D.** 1:10

**32.**

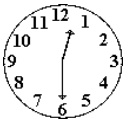

What time is it?

**A.** 6:00
**B.** 12:30
**C.** 6:30
**D.** 12:00

**33.** What are the next three numbers?

97, 98, 99, ___, ___, ___

**A.** 97, 98, 99
**B.** 94, 95, 96
**C.** 100, 101, 102
**D.** 101, 102, 103

**34.** What are the next three numbers?

72, 73, 74, ___, ___, ___

**A.** 75, 76, 77
**B.** 72, 73, 74
**C.** 76, 77, 78
**D.** 74, 75, 76

**35.** Which number below matches this word?

TWO HUNDRED FORTY-THREE

**A.** 20,043
**B.** 243
**C.** 200,403
**D.** 234

**36.** Choose the word name for 54.

**A.** forty-five
**B.** five-four
**C.** five tens forty
**D.** fifty-four

**37.**

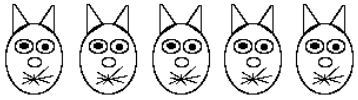

How many eyes are on these cats?

**A.** 5 sets of 2
**B.** 5 sets of 1
**C.** 2 sets of 2
**D.** 2 sets of 5

**38.**

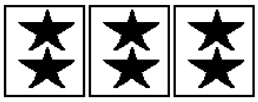

How many stars?

**A.** 2 sets of 3
**B.** 2 sets of 1
**C.** 3 sets of 2
**D.** 3 sets of 3

**39.** Which number is LESS THAN the other?

23 or 51

**A.** 23
**B.** 51
**C.** They are equal.

**40.** Which is GREATER?

13 or 31

**A.** 13
**B.** 31
**C.** They are equal.

**41.** Find the expanded form: 301.

**A.** 300 + 1
**B.** 300 + 10
**C.** 30 + 10
**D.** 300 + 10 + 0

**42.** What number is expressed by 300 + 60?

**A.** 3,060
**B.** 306
**C.** 360
**D.** 3,600

**43.** Round the number 68 to the nearest ten.

**A.** 65
**B.** 69
**C.** 60
**D.** 70

**44.** Round the number 93 to the nearest ten.

**A.** 80
**B.** 85
**C.** 90
**D.** 97

**45.** Which choice shows the correct way to count by 5's?

**A.** 20, 30, 40, 50, 60
**B.** 20, 25, 30, 40, 45
**C.** 20, 25, 30, 35, 40
**D.** 20, 25, 35, 45, 55

**46.** Count by 4's.
Complete the pattern.

4, 8, 12, 16, 20, __, __, __,36

**A.** 24, 28, 32
**B.** 22, 26, 29
**C.** 28, 30, 34
**D.** 26, 28, 32

**47.** Look at the chart and then answer the question.

**Adelina's Homework** =1 hour

| | Mon. | Tues. | Wed. | Thurs. |
|---|---|---|---|---|
| Homework | | | | |

Which night of the week did Adelina have the most homework?

**A.** Monday
**B.** Tuesday
**C.** Wednesday
**D.** Thursday

**48.** Look at the chart and then answer the question.

| Time | Temperature |
|---|---|
| 10 sec. | 70 degrees |
| 20 sec. | 78 degrees |
| 30 sec. | 83 degrees |
| 40 sec. | 90 degrees |

At what time was the temperature the lowest?

**A.** 10 sec.
**B.** 20 sec.
**C.** 30 sec.
**D.** 40 sec.

**49.** What is the missing SYMBOL?

$$\begin{array}{r} 10 \\ \square\ 5 \\ \hline 50 \end{array}$$

**A.** +
**B.** -
**C.** x
**D.** =

**50.** What is the missing DIGIT?

$$\begin{array}{r} 191 \\ +\square 06 \\ \hline 897 \end{array}$$

**A.** 5
**B.** 6
**C.** 7
**D.** 8

**51.** Complete the pattern.

44, 46, 48, ___, ___, ___

**A.** 49, 50, 51
**B.** 50, 52, 54
**C.** 48, 49, 50
**D.** 50, 51, 52

**52.** Are these numbers odd or even?

12, 14, 16, 18, 20

**A.** odd
**B.** even

**53.** What is the missing number?

$8 + 1 = \square + 8$

**A.** 1
**B.** 8
**C.** 9
**D.** 2

**54.** What is the missing number?

$10 + 3 = 3 + \square$

**A.** 10
**B.** 13
**C.** 7
**D.** 3

**55.** Replace the ? with a plus (+) or a minus (-) sign.

5 ? 3 = 8

**A.** +
**B.** -

**56.** Replace the ? with a plus (+) or a minus (-) sign.

6 ? 2 = 4

**A.** +
**B.** -

**57.** Which number comes right AFTER this number?

17

**A.** 20
**B.** 15
**C.** 18
**D.** 10

**58.** Which number comes right BEFORE this number?

27

**A.** 28
**B.** 29
**C.** 26
**D.** 25

**59.**

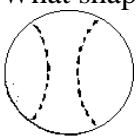

What shape is the ball?

**A.** pyramid
**B.** cone
**C.** cylinder
**D.** sphere

**60.** 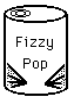


What shape is this soda pop can?

**A.** cone
**B.** sphere
**C.** cube
**D.** cylinder

**61.**

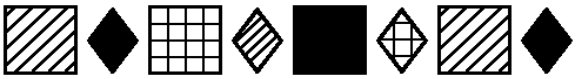

Which shape comes next in the pattern?

**A.** 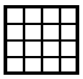

**B.** 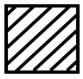

**C.** 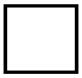

**D.** 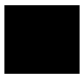

**62.**

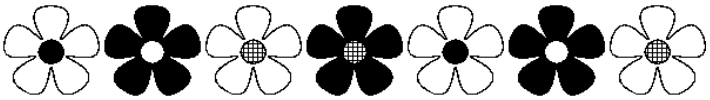

Which shape comes next?

**A.** 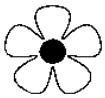

**B.** 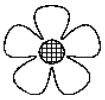

**C.** 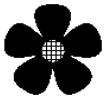

**D.** 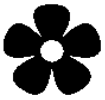

**63.** 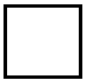 is a _____.

**A.** diamond
**B.** square
**C.** oval
**D.** triangle

**64.** 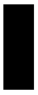 is a _____.

**A.** square
**B.** rectangle
**C.** diamond
**D.** kite

**65.**

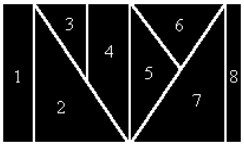

Which two figures are exactly the same size and shape?

**A.** 2 and 7
**B.** 1 and 8
**C.** 3 and 6
**D.** 2 and 5

**66.**

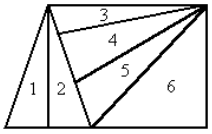

Which two figures are exactly the same size and shape?

**A.** 3 and 4
**B.** 1 and 2
**C.** 4 and 5
**D.** 1 and 6

**67.** Which group of coins shows the <u>most</u> money?

**A.** 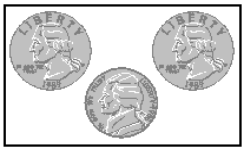

**B.** 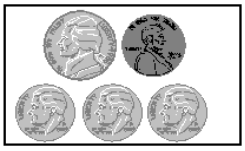

**C.** 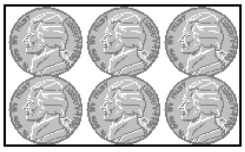

**D.** 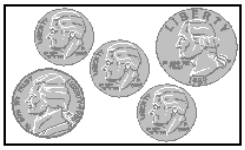

**68.** Who has the <u>most</u> money?

**A.** 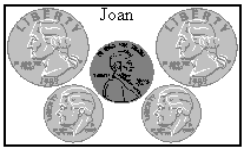


**B.** 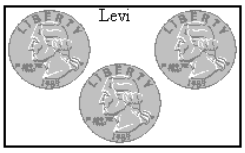


**C.** 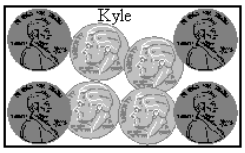


**D.** 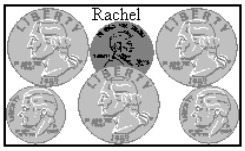


**69.** Subtract.

```
  35
- 12
```

**A.** 23
**B.** 33
**C.** 21
**D.** 31

**70.** Subtract.

```
  88
- 32
```

**A.** 65
**B.** 66
**C.** 55
**D.** 56

**71.**

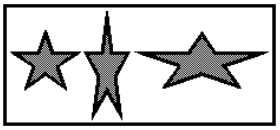

Which shape belongs in the box?

**A.** 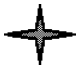

**B.** 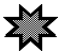

**C.** 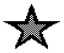

**D.** 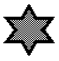

**72.**

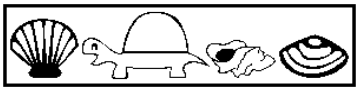

Which item in the box does NOT belong?

**A.** 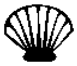

**B.** 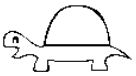

**C.** 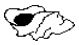

**D.** 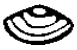

**73.** Pick the picture that shows more than half of the parts are shaded gray.

**A.** 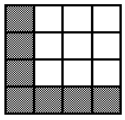

**B.** 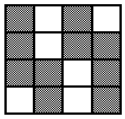

**C.** 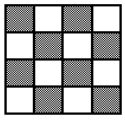

**D.** 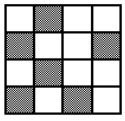

**74.** Pick the picture that shows almost one whole is shaded black.

**A.** 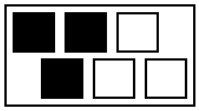

**B.** 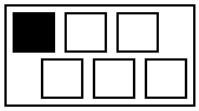

**C.** 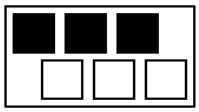

**D.** 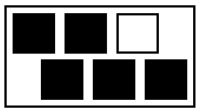

**75.** Which picture shows 5 equal parts?

**A.** 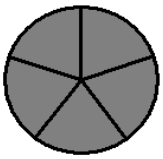

**B.** 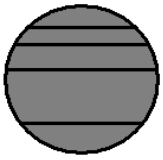

**C.** 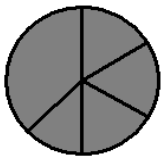

**D.** 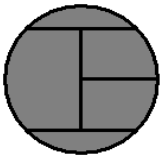

**76.** Which picture shows 4 equal parts?

**A.** 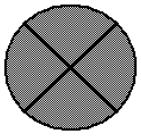

**B.** 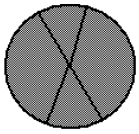

**C.** 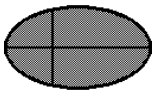

**D.** 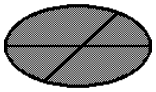

**77.** Pick the picture that shows 3 out of 4 parts are shaded.

**A.** 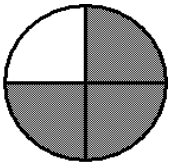

**B.** 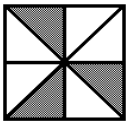

**C.** 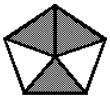

**D.** 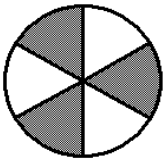

**78.** Pick the picture that shows 2 out of 4 parts are shaded.

**A.** 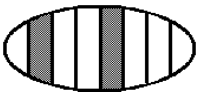

**B.** 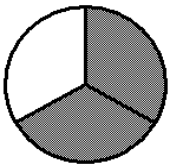

**C.** 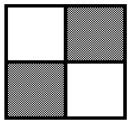

**D.** 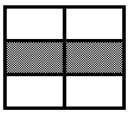

**79.** Annie is naming her dog. If she picks one of the names below out of a hat without looking, which would be true?

Princess Snowy Flower

**A.** Snowy is least likely to be picked.

**B.** Princess is more likely to be picked than Flower.

**C.** Princess, Snowy, and Flower are equally likely to be picked.

**D.** Flower is most likely to be picked.

**80.**

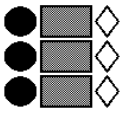

Jonas is making a necklace. These beads are in the bead box. If one bead falls out of the box, which would be true?

**A.** ◇ is more likely to fall out than ▭.

**B.** ▭ is less likely to fall out than ●.

**C.** ▭, ●, and ◇ are equally likely to fall out.

**D.** ● is more likely to fall out than ◇.

**81.** Which number sentence belongs in the fact family for 8, 15, and 23?

**A.** 15 - 8 = 7
**B.** 12 - 8 = 4
**C.** 8 + 23 = 31
**D.** 8 + 15 = 23

**82.** Which number sentence belongs in the fact family for 30, 17, and 13?

**A.** 17 - 13 = 4
**B.** 43 - 13 = 30
**C.** 13 + 17 = 30
**D.** 13 + 30 = 43

**83.** Pick the square that is cut in thirds.

**A.** 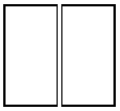

**B.** 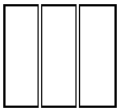

**C.** 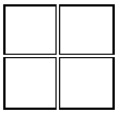

**D.** 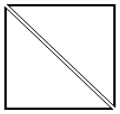

**84.**

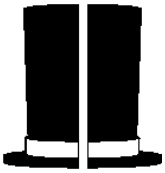

The hat is cut in _____ .

**A.** fourths
**B.** thirds
**C.** half
**D.** fifths